Gleichungen auflösen

Boxenanordnung	Gleichung	Operation
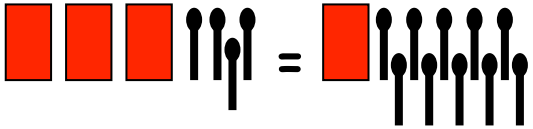	3x + 4 = x + 10	- 4
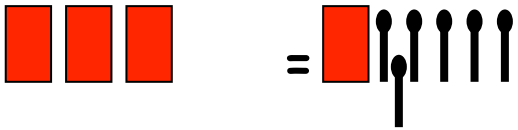	3x = x + 6	- x
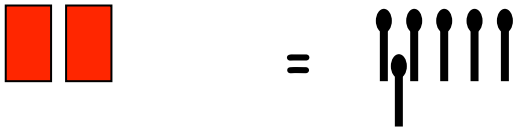	2x = + 6	: 2
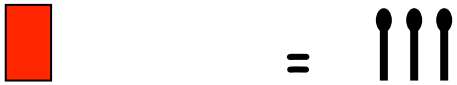	x = + 3	

In einer x-Box hat es also 3 Hölzchen.