LEVEL 2

1

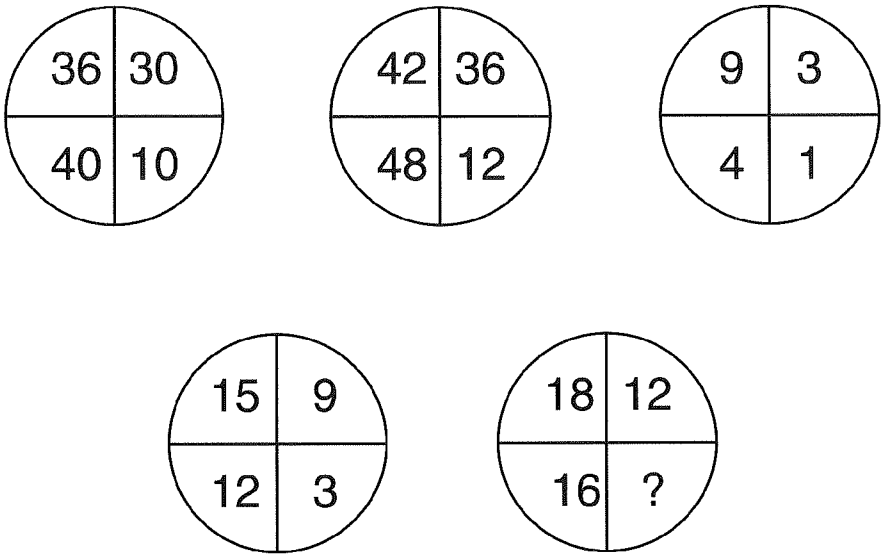

Wenn man für alle Kreise dieselbe Formel anwendet, wie lautet dann die fehlende Zahl?

2

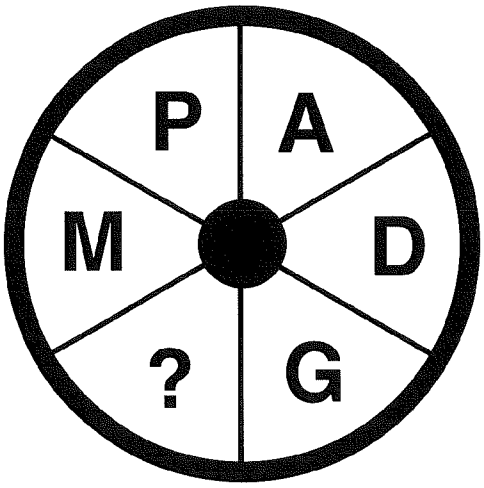

Welcher Buchstabe fehlt?

3

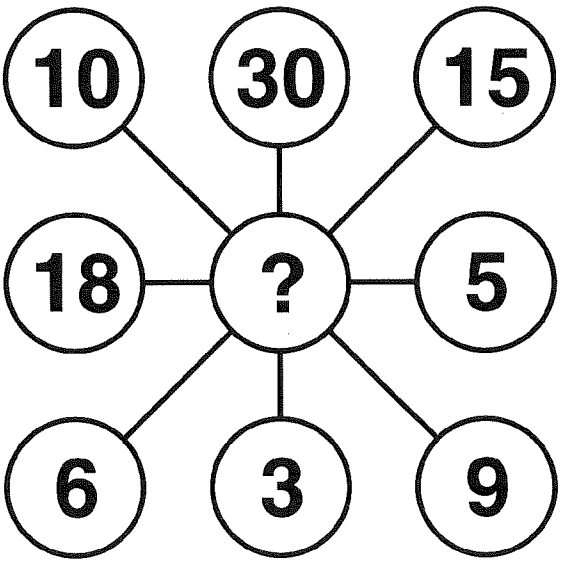

Wie lautet die Zahl in der Mitte?

4

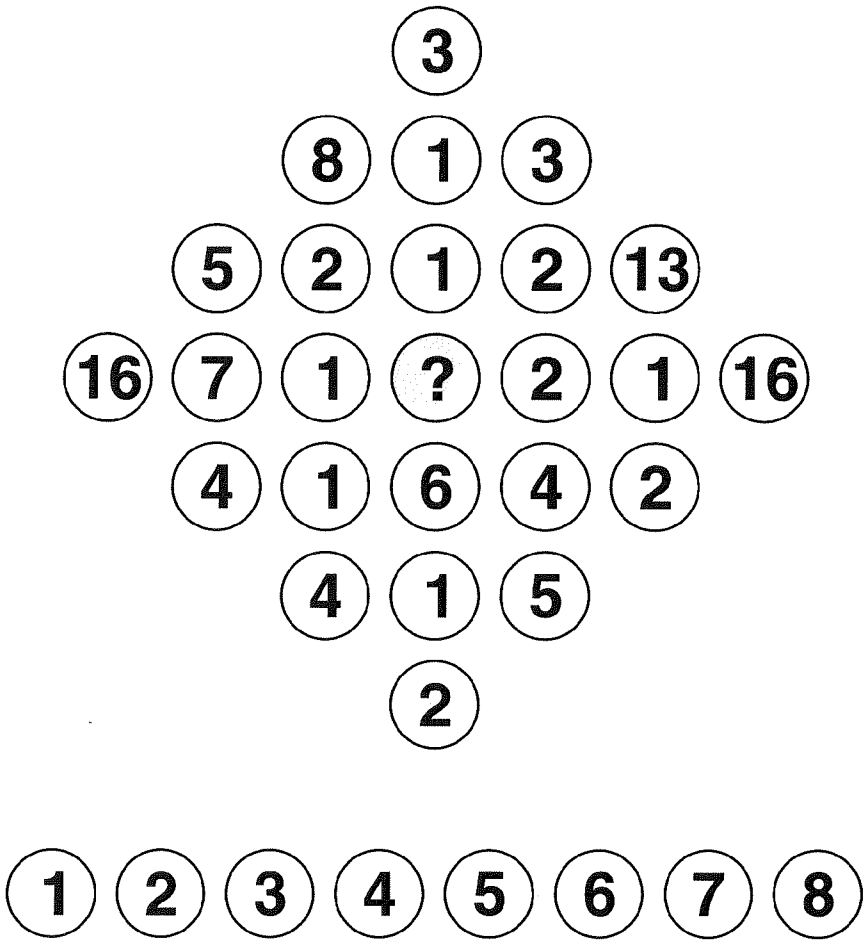

Welche Zahl aus der unteren Reihe fehlt hier?

5

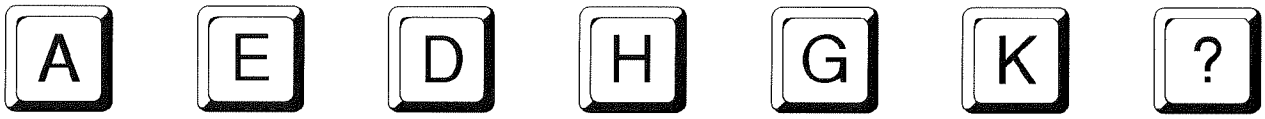

Welcher Buchstabe gehört ins freie Feld?

LEVEL 2

6

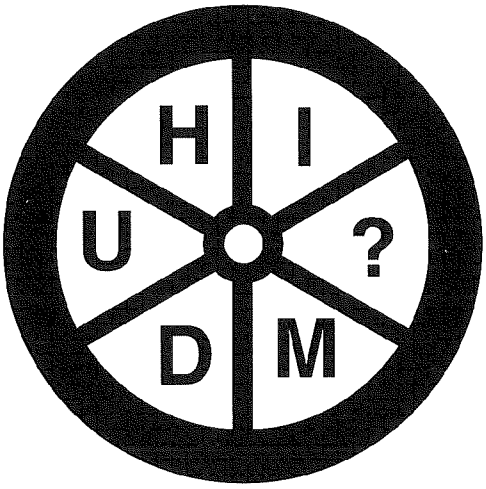

Welcher Buchstabe fehlt?

7

Welche Zahl fehlt in dem leeren Feld?

377	196	426
1791	444	1902
321	808	523
826		982

8

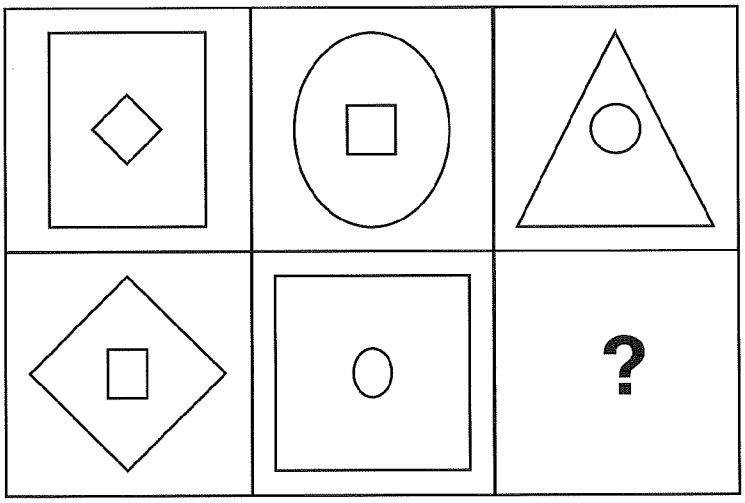

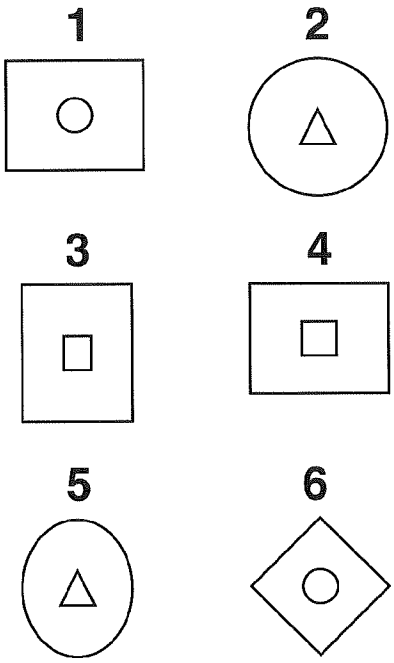

Welche Zeichnung setzt die Reihe fort?

9

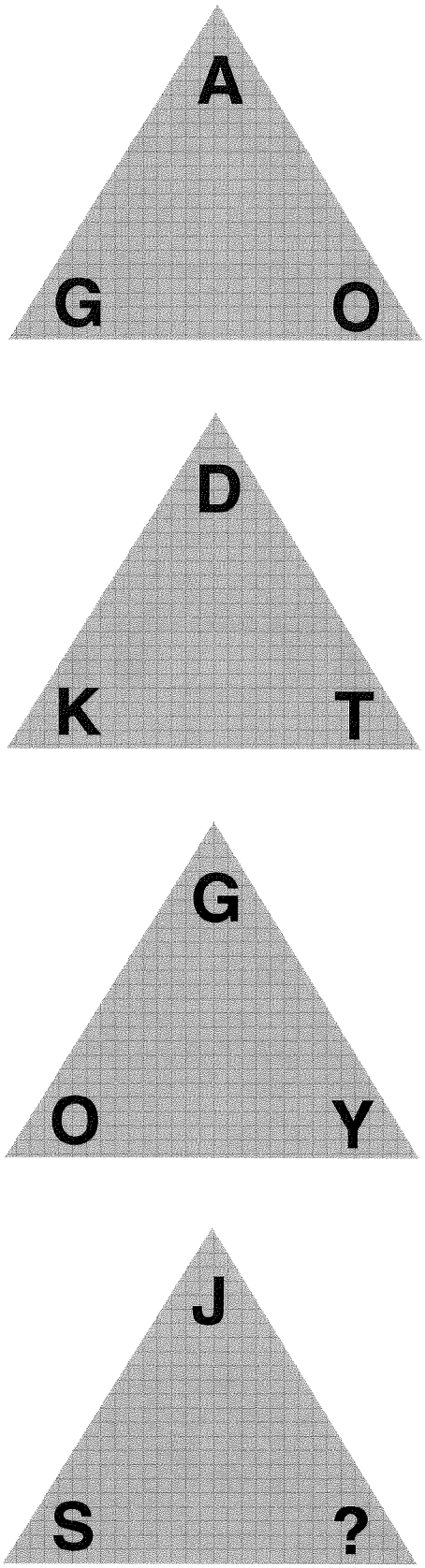

Welcher Buchstabe fehlt im vierten Dreieck?

10

Wie lautet die fehlende Zahl?

4	5	2	7
6	8	7	7
2	1	2	1
3	5	6	?

11

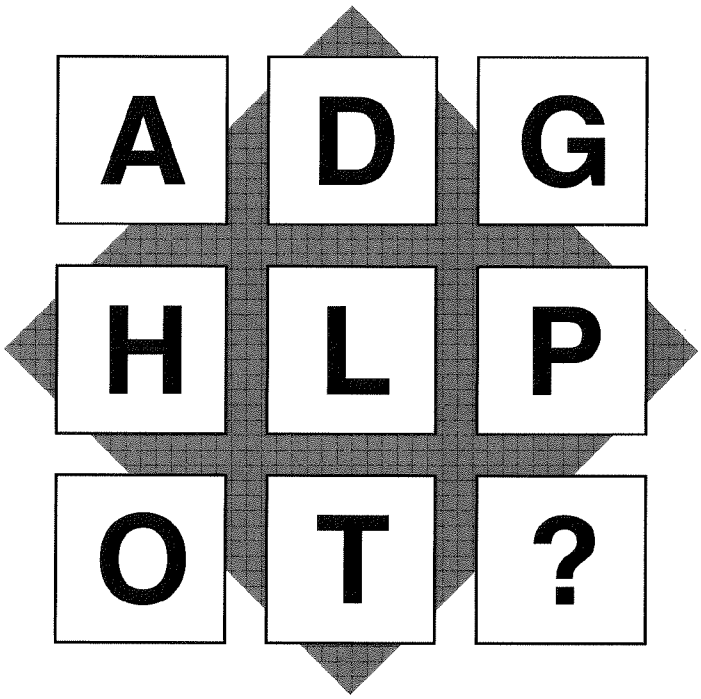

Welcher Buchstabe vervollständigt die Folge?

LEVEL 2

12

Welche Zeichnung paßt nicht dazu?

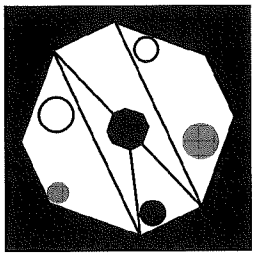

1

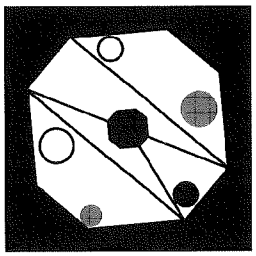

2

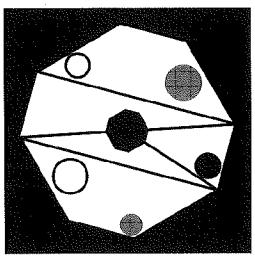

3

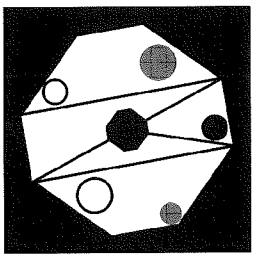

4

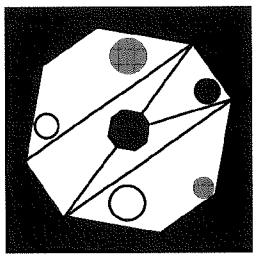

5

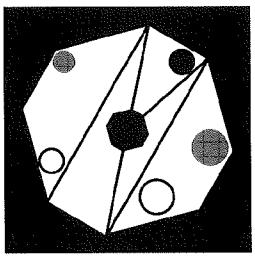

6

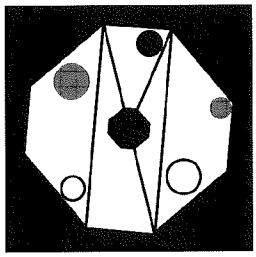

7

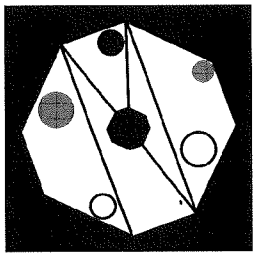

8

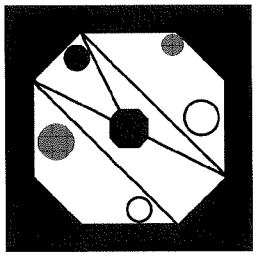

9

13

Wenn man für jedes Zahlendreieck dieselbe Formel anwendet, wie lauten die fehlenden Zahlen?

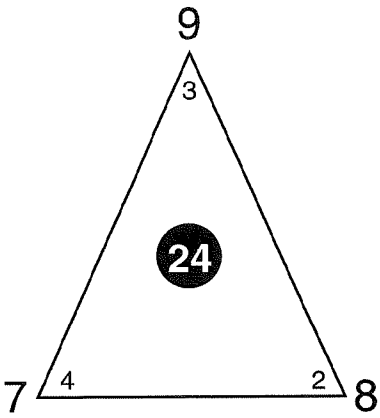

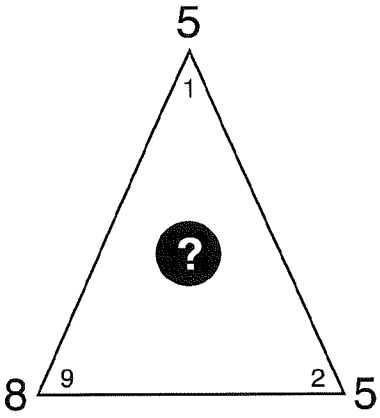

A

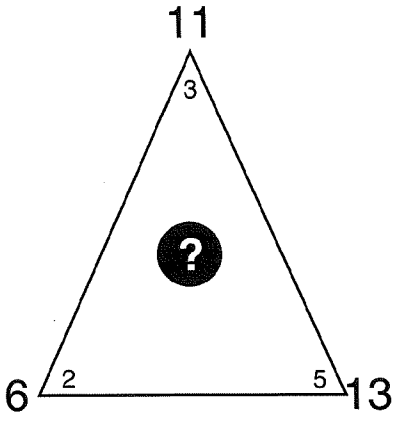

B

LEVEL 2

14

Wie lautet die fehlende Zahl?

4	6	2	8	7	3
7	10	1	12	9	?

15

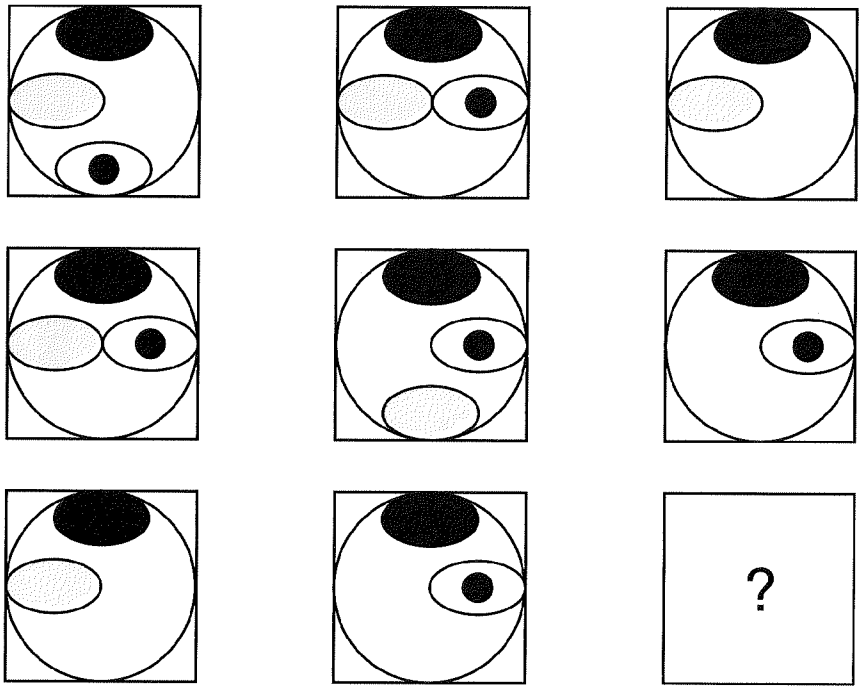

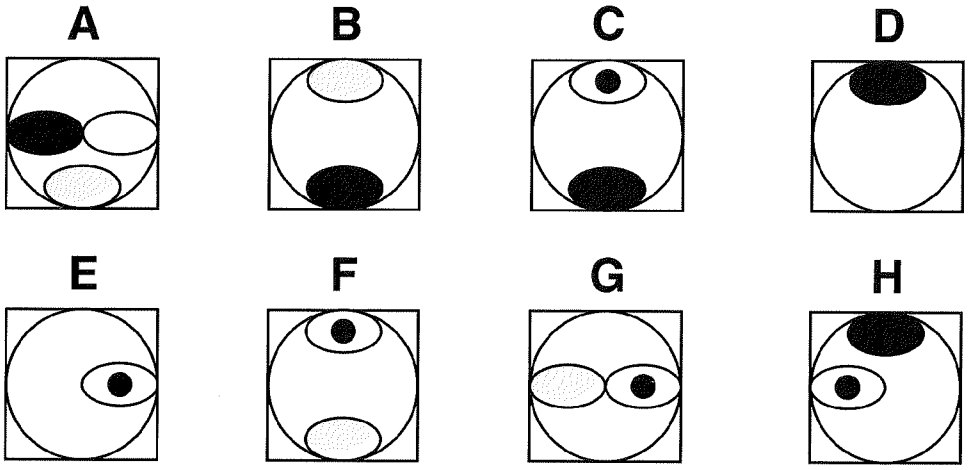

Welches der unten angeführten Bilder setzt die Reihe fort?

LEVEL 2

16

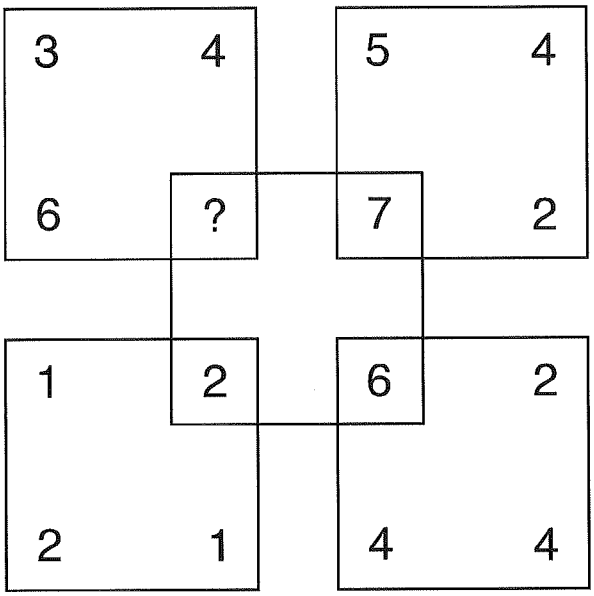

Welche Zahl ersetzt das Fragezeichen?

17

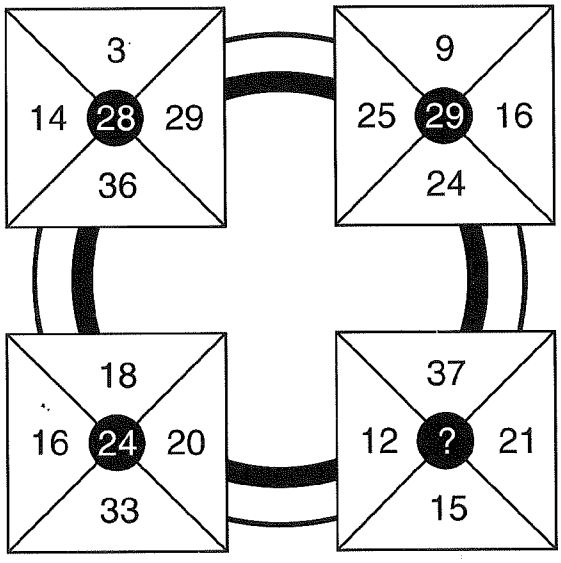

Wie lautet die fehlende Zahl?

18

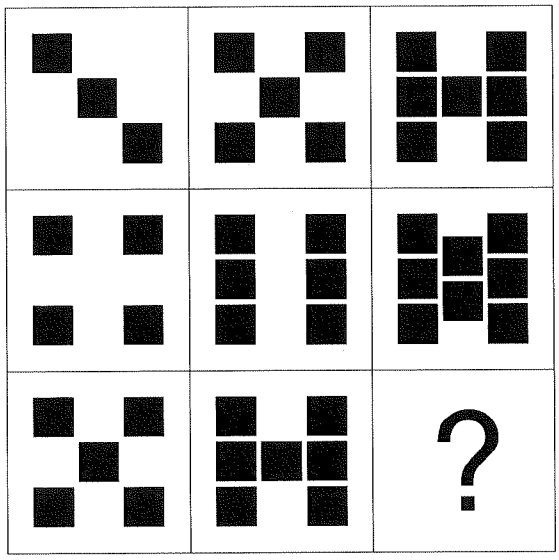

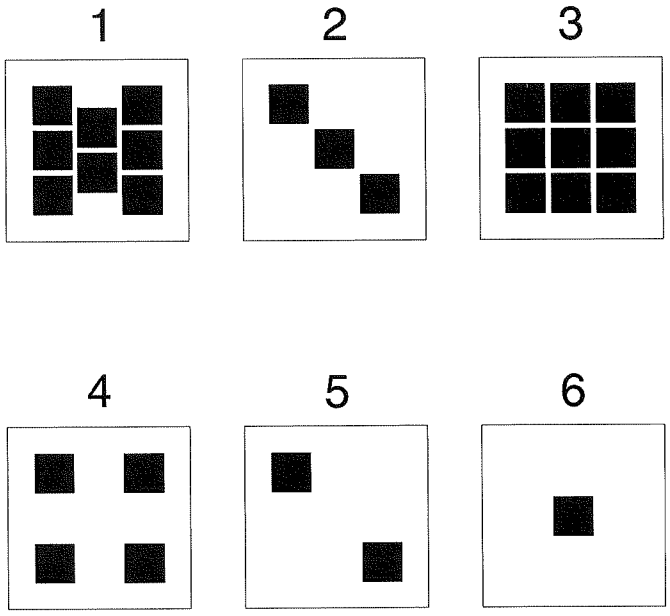

Welches der sechs numerierten Quadrate ergänzt die Serie?

LEVEL 2

19

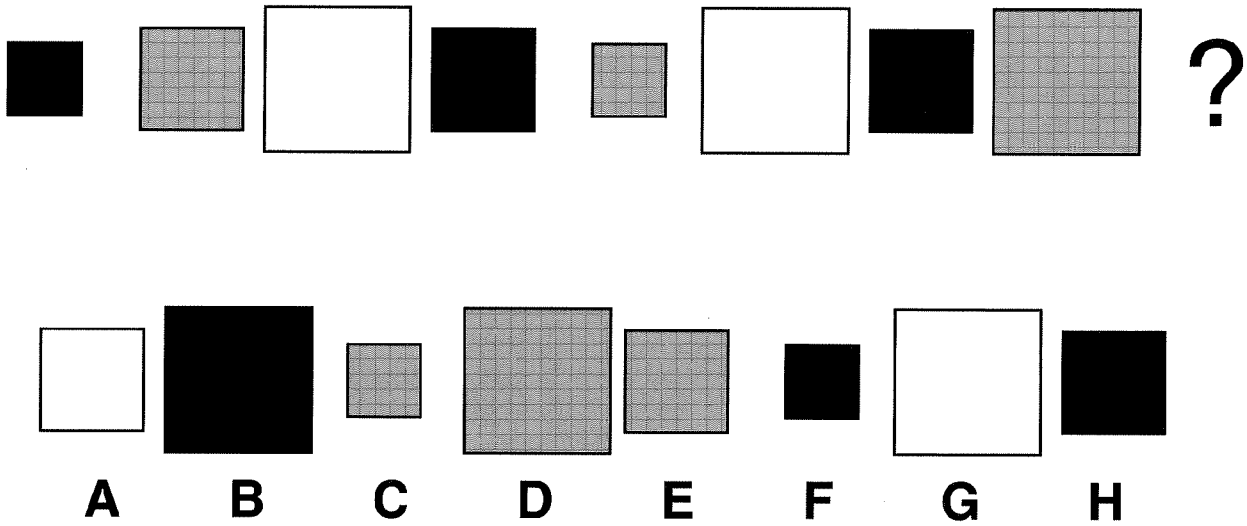

Welches Quadrat steht am Ende der Reihe?

20

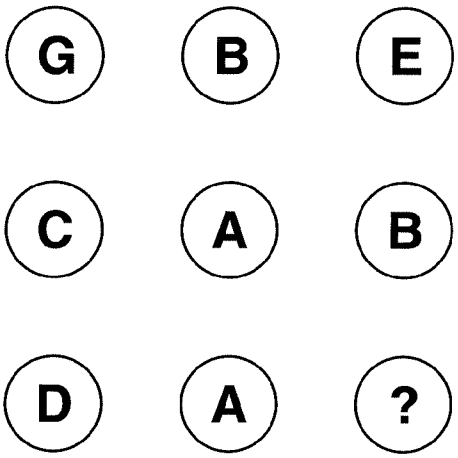

Welcher Buchstabe vervollständigt die Reihe?

21

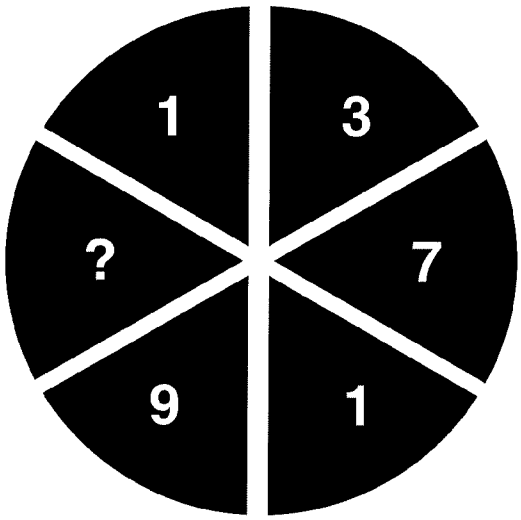

Wie lautet die fehlende Zahl?

22

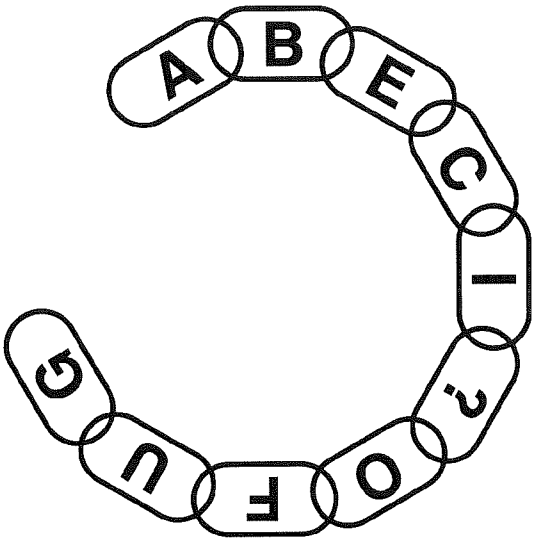

Welcher Buchstabe fehlt in der Kette?

23

Wie lautet die fehlende Zahl?

8	9	1
16	?	7
8	14	6

24

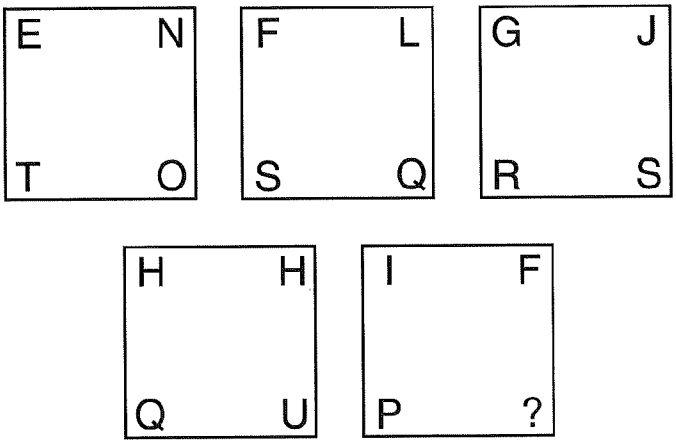

Welcher Buchstabe gehört an die Stelle des Fragezeichens?

25

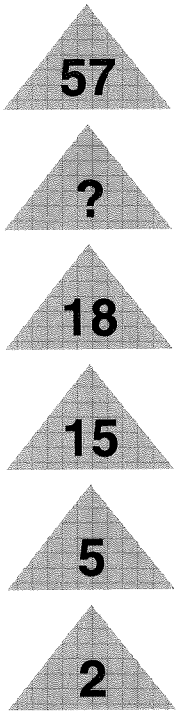

Welche Zahl fehlt in der Reihe?

LEVEL 2

26

Welches Rechteck ist die Lösung?

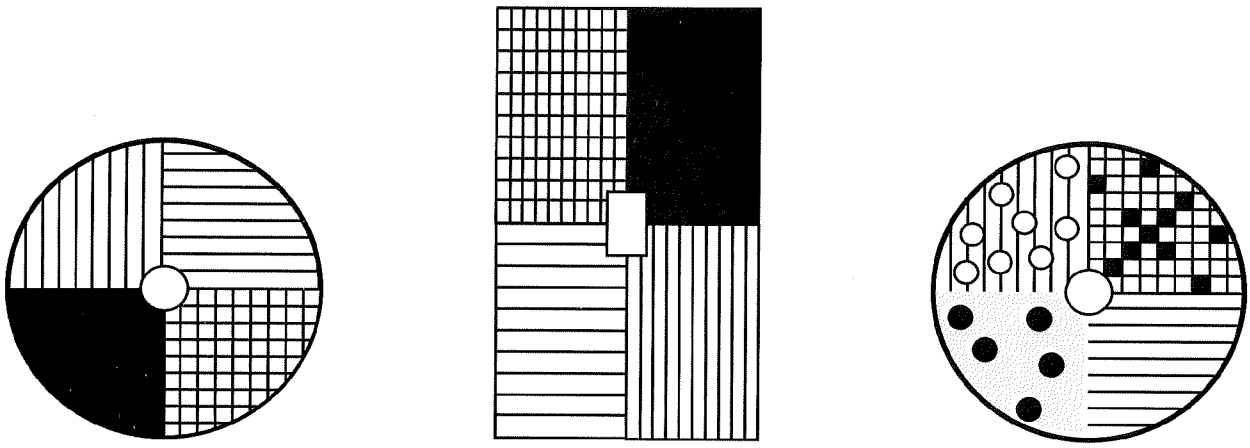

A ist zu B wie C ist zu:

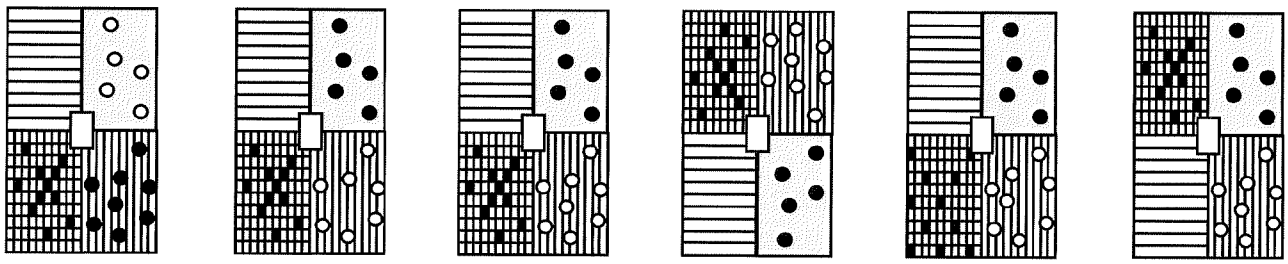

D E F G H I

27

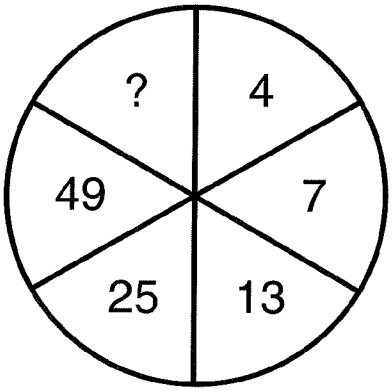

Wie lautet die fehlende Zahl?

28

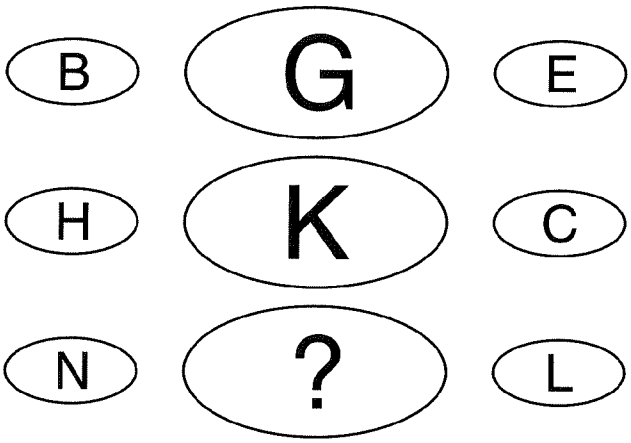

Welcher Buchstabe fehlt?